Identify 2D Shapes and 3D Objects

Using the word bank, write the correct name of each 2D shape and 3D object below.

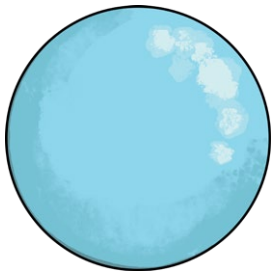	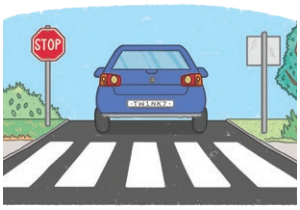	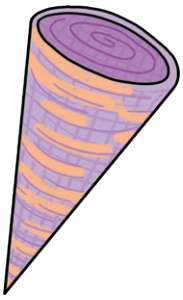	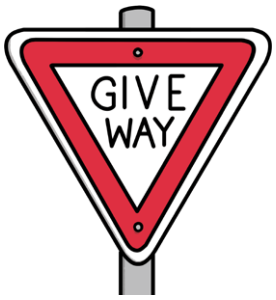
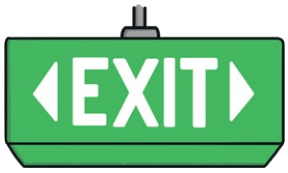	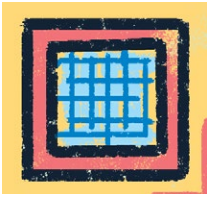	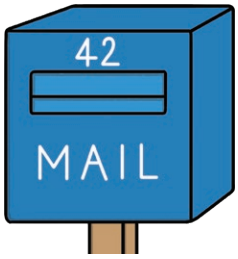	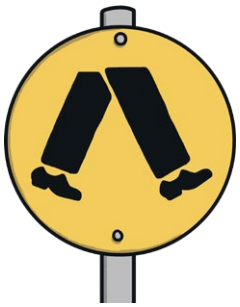

Word Bank

sphere	cone	triangle	circle
square	rectangle	rectangular prism	cube